Filling in NumberLines

Name:

Fill in the blanks on the number line. Each numberline increments by 1.

1)

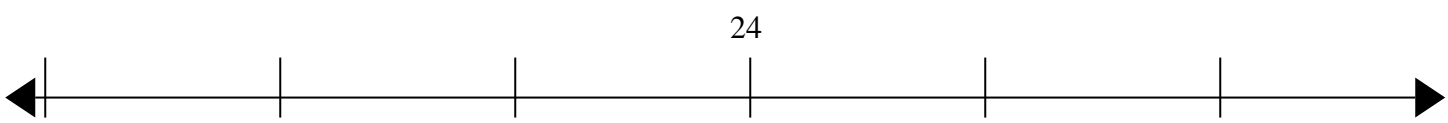

2)

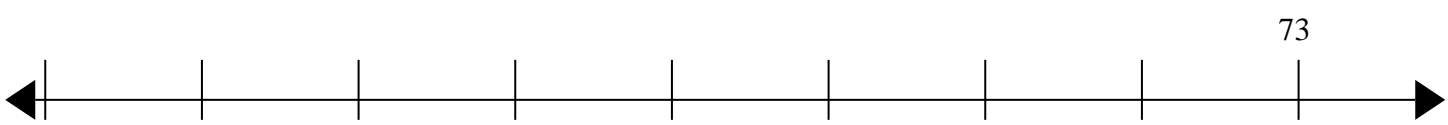

3)

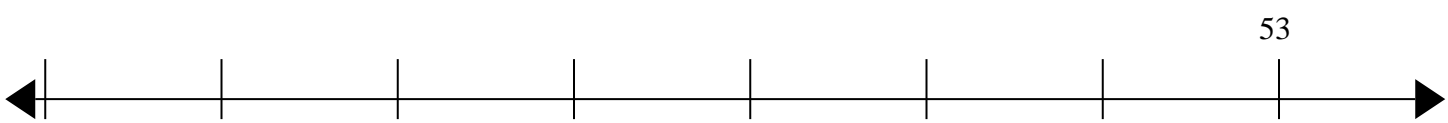

4)

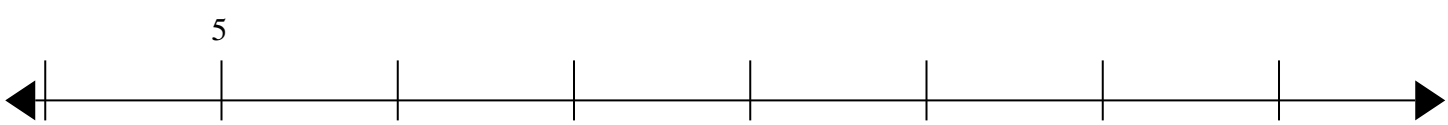

5)

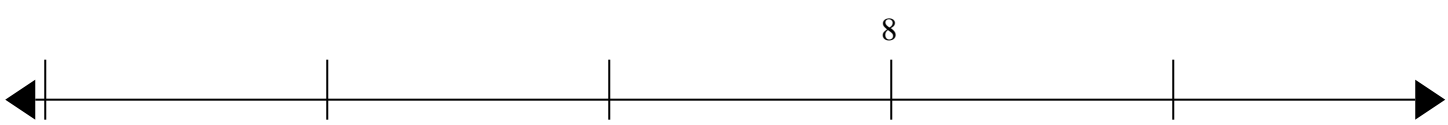

6)

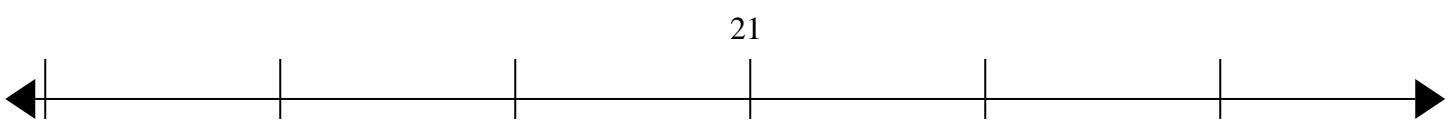

7)

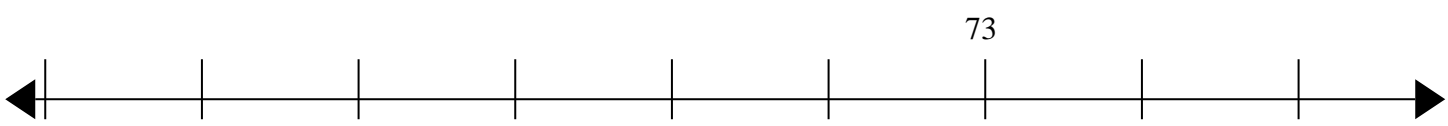

8)

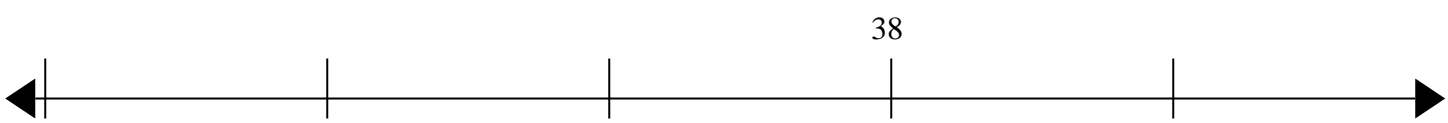

9)

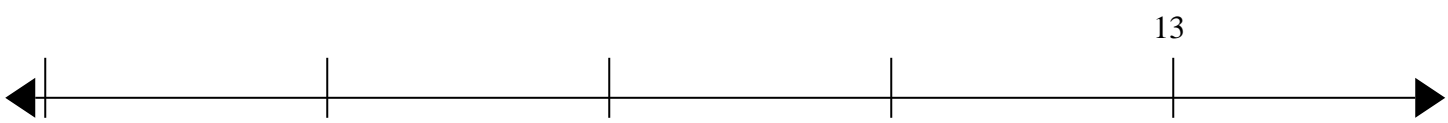

10)

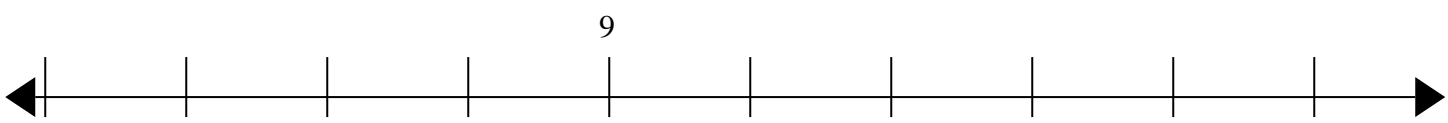

1-10	90	80	70	60	50	40	30	20	10	0

Filling in NumberLines Name: **Answer Key**

Fill in the blanks on the number line. Each numberline increments by 1.

1)

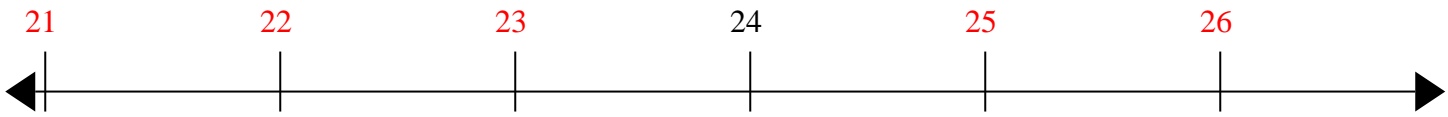

2)

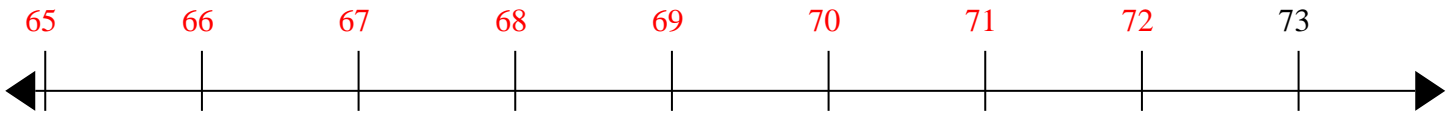

3)

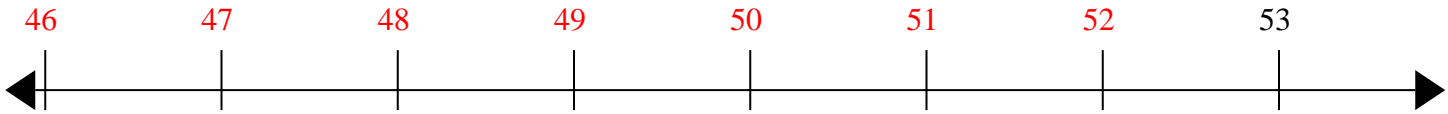

4)

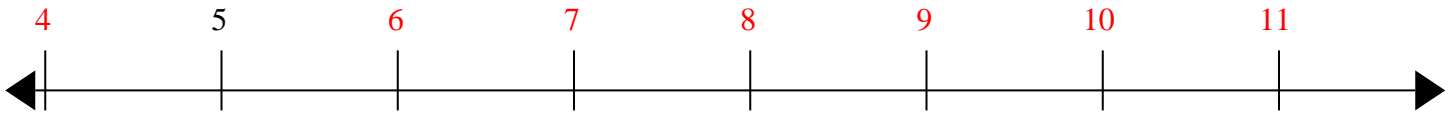

5)

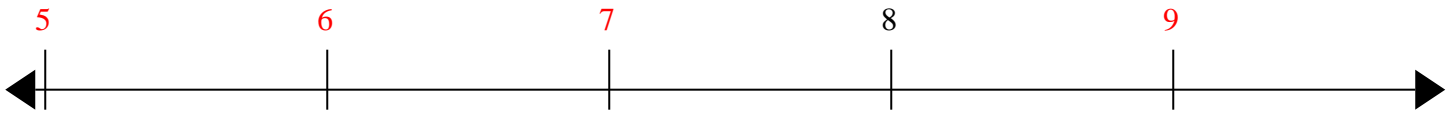

6)

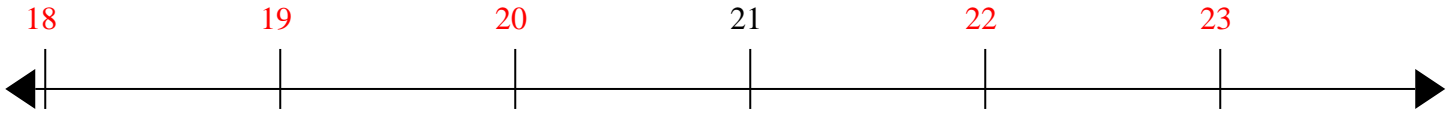

7)

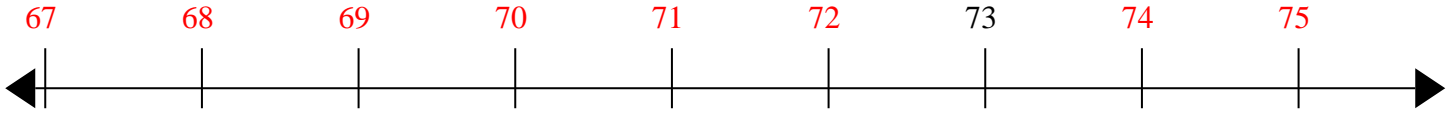

8)

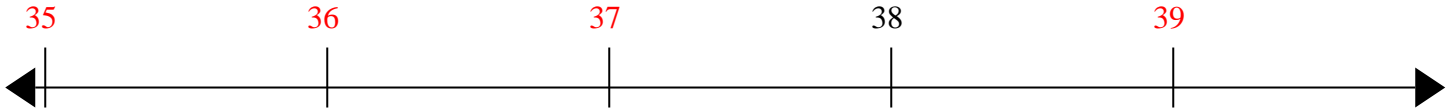

9)

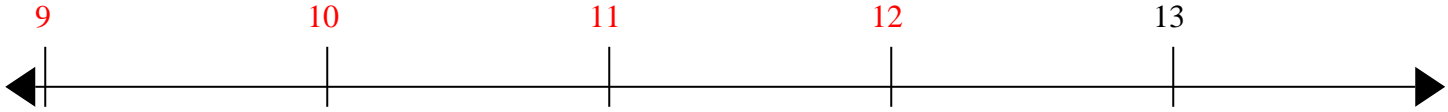

10)

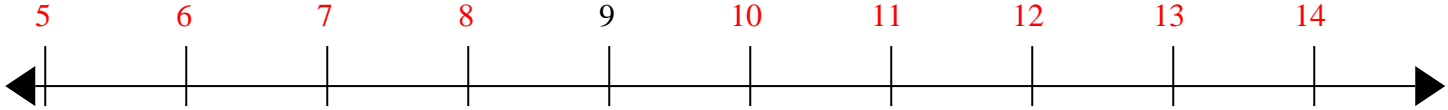

1-10	90	80	70	60	50	40	30	20	10	0